1ねんせい

# さくらんぼけいさん ひきざん ステップ３（4）

ねん　　くみ　なまえ

(1) 13-4=

(2) 17-8=

(3) 14-5=

(4) 13-9=

(5) 11-4=

(6) 15-6=

(7) 12-8=

(8) 16-7=

(9) 14-5=

(10) 13-4=

(11) 17-9=

(12) 11-2=

(13) 16-9=

(14) 12-8=

(15) 15-8=

(16) 14-7=

幼児・小学生・中学生向けの無料学習プリントサイト 学習プリント.com

このプリントはウェブサイトで無料ダウンロードできます　http:// 学習プリント .com