1ねんせい

さくらんぼけいさん ひきざん ステップ２（3）

ねん　　くみ　なまえ

(1) 12-3=

10

(2) 16-8=

10

(3) 11-6=

10

(4) 13-5=

10

(5) 17-8=

10

(6) 12-9=

10

(7) 14-9=

10

(8) 11-8=

10

(9) 13-7=

10

(10) 15-7=

10

(11) 11-5=

10

(12) 16-9=

10

(13) 12-8=

10

(14) 11-2=

10

(15) 18-9=

10

(16) 14-5=

10