1ねんせい

さくらんぼけいさん ひきざん ステップ 1（5）

ねん　　くみ　なまえ

(1) 11-5= □
10 1

(2) 11-4= □
10 1

(3) 11-3= □
10 1

(4) 11-2= □
10 1

(5) 13-4= □
10 3

(6) 18-9= □
10 8

(7) 11-6= □
10 1

(8) 16-7= □
10 6

(9) 12-8= □
10 2

(10) 15-6= □
10 5

(11) 14-9= □
10 4

(12) 17-8= □
10 7

(13) 13-5= □
10 3

(14) 16-9= □
10 6

(15) 11-4= □
10 1

(16) 14-5= □
10 4

幼児・小学生・中学生向けの無料学習プリントサイト 学習プリント.com

このプリントはウェブサイトで無料ダウンロードできます　http:// 学習プリント .com