1ねんせい

さくらんぼけいさん ひきざん ステップ 1（3）

ねん　　くみ　なまえ

(1) 18-9= □
10 8

(2) 17-9= □
10 7

(3) 17-8= □
10 7

(4) 16-9= □
10 6

(5) 16-8= □
10 6

(6) 16-7= □
10 6

(7) 15-9= □
10 5

(8) 15-8= □
10 5

(9) 15-7= □
10 5

(10) 15-6= □
10 5

(11) 14-9= □
10 4

(12) 14-8= □
10 4

(13) 14-7= □
10 4

(14) 14-6= □
10 4

(15) 14-5= □
10 4

(16) 13-9= □
10 3

幼児・小学生・中学生向けの無料学習プリントサイト 学習プリント.com

このプリントはウェブサイトで無料ダウンロードできます　http:// 学習プリント .com