1ねんせい

さくらんぼけいさん ひきざん ステップ 1（2）

ねん　　くみ　なまえ

(1) 13-6= □
10 3

(2) 13-7= □
10 3

(3) 13-8= □
10 3

(4) 13-9= □
10 3

(5) 14-5= □
10 4

(6) 14-6= □
10 4

(7) 14-7= □
10 4

(8) 14-8= □
10 4

(9) 14-9= □
10 4

(10) 15-6= □
10 5

(11) 15-7= □
10 5

(12) 15-8= □
10 5

(13) 15-9= □
10 5

(14) 16-7= □
10 6

(15) 16-8= □
10 6

(16) 16-9= □
10 6

幼児・小学生・中学生向けの無料学習プリントサイト 学習プリント.com

このプリントはウェブサイトで無料ダウンロードできます　http:// 学習プリント .com